AQA

PRACTICE PAPER SET 4

Please write clearly, in block capitals.

Centre number | | | | | | Candidate number | | | | |

Surname _____

Forename(s) _____

Candidate signature _____

GCSE MATHEMATICS

F

Foundation Tier Paper 1 Non-Calculator

Exam Date Morning Time allowed: 1 hour 30 minutes

Materials

For this paper you must have:

- mathematical instruments

You must **not** use a calculator.

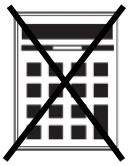

Instructions

- Use black ink or black ball-point pen. Draw diagrams in pencil.
- Answer **all** questions.
- You must answer the questions in the spaces provided. Do not write outside the box around each page or on blank pages.
- Do all rough work in this book. Cross through any work you do not want to be marked.

Information

- The marks for questions are shown in brackets.
- The maximum mark for this paper is 80.
- You may ask for more answer paper, graph paper and tracing paper. These must be tagged securely to this answer book.

Advice

- In all calculations, show clearly how you work out your answer.

For Examiner's Use	
Pages	Mark
2 - 3	
4 - 5	
6 - 7	
8 - 9	
10 - 11	
12 - 13	
14 - 15	
16 - 17	
18 - 19	
20 - 21	
22 - 23	
24 - 25	
TOTAL	

Do not write outside the box

Answer **all** questions in the spaces provided.

1 Solve $\frac{x}{6} = 12$

Circle your answer.

[1 mark]

2 6 18 72

2 Circle **all** the numbers that have 11 as a factor.

[1 mark]

121 122 132 133

3 Does a cuboid have **more** faces, edges or vertices?

Circle your answer.

[1 mark]

faces edges vertices

Do not write outside the box

4 Which shape is **not** a polygon?

Circle the correct letter.

[1 mark]

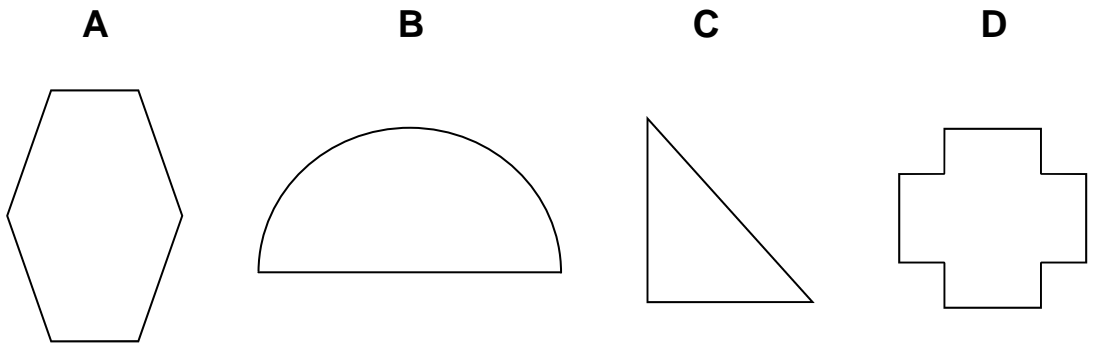

Turn over for the next question

4

Do not write outside the box

5 This is how the scores in a quiz are worked out.

Correct answer	3 points
No answer	–1 point
Incorrect answer	–2 points

5 (a) Team A answer 7 of their first 10 questions.

They give 5 correct answers and 2 incorrect answers.

How many points do they score on the 10 questions?

[2 marks]

Answer _____

Do not write outside the box

5 (b) Team B score 17 points on the first 10 questions.

Complete the table.

[3 marks]

	Number of questions	**Total points**
Correct answer		
No attempt		
Incorrect answer		
	Total = 10	Total = 17

Turn over for the next question

5

Do not write outside the box

6 Which of these is smallest

25 centimetres as a fraction of 2 metres

or 30 grams as a fraction of 2 kilograms

or 11 pence as a fraction of £1 ?

You **must** show your working.

[5 marks]

Answer _____

Do not write outside the box

7 In a bag of coins

there are 36 coins

there is £6 altogether

$\frac{3}{4}$ of the coins are 10p coins

there are **no** £1 or £2 coins.

Work out **one** possible set of coins.

Complete the table.

[4 marks]

Coin	**Number**
	Total = 36

9

Do not write outside the box

8 Here are the scores of 10 students in two tests.

Test A	3	6	8	9	9	10	11	12	13	15
Test B	6	5	10	11	10	5	18	17	20	14

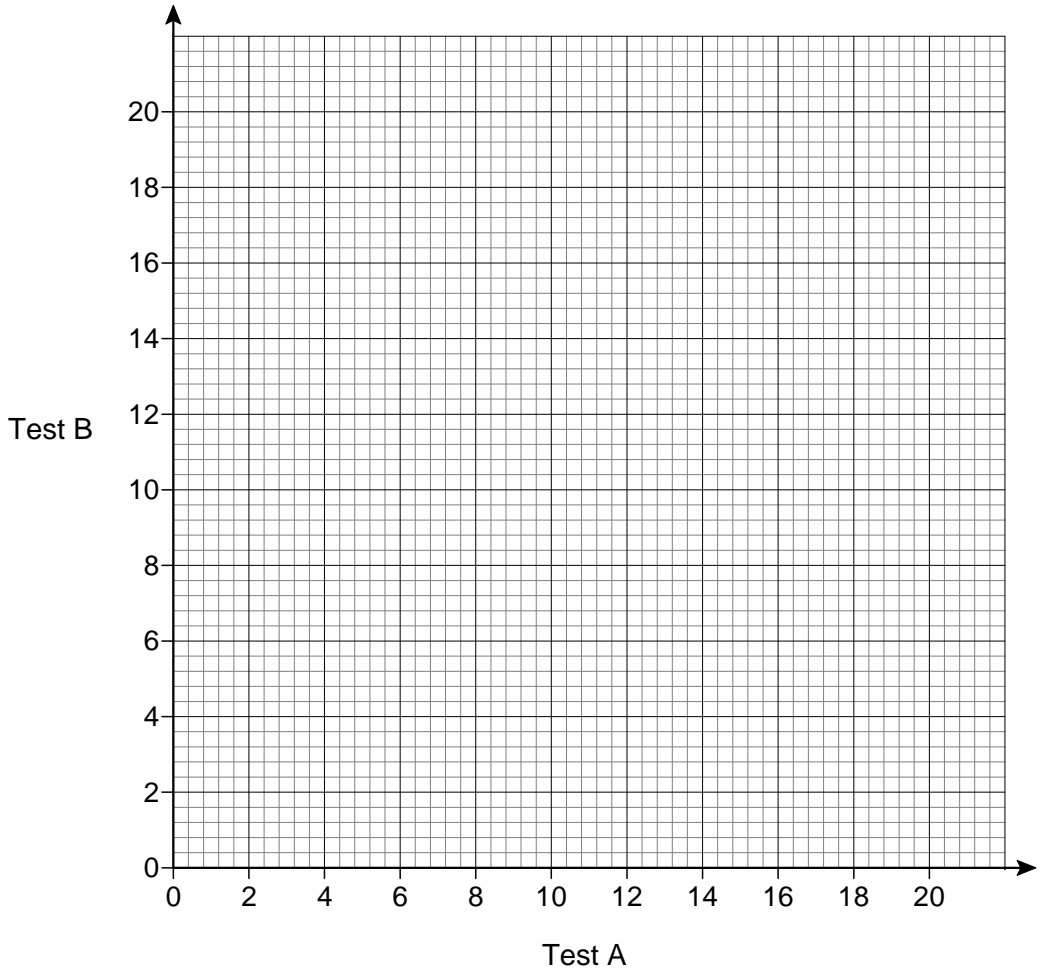

8 (a) Plot the scores on the scatter graph.

[2 marks]

8 (b) What is the median score for test A?

[1 mark]

Answer _____

Do not write outside the box

8 (c) The data for one of the students on Test B seems unusual.

On the scatter graph, put a circle around the point that represents this student.

Give a reason for your choice.

[2 marks]

Turn over for the next question

5

Do not write outside the box

9 The cost of fuel is £1.10 per litre.

1 gallon = 4.5 litres

9 (a) Work out the cost of 1 gallon.

[3 marks]

Answer £ _____

9 (b) A car travels 35 miles per gallon of fuel.

How many gallons are used for a journey of 105 miles?

[2 marks]

Answer _____ gallons

Do not write outside the box

10

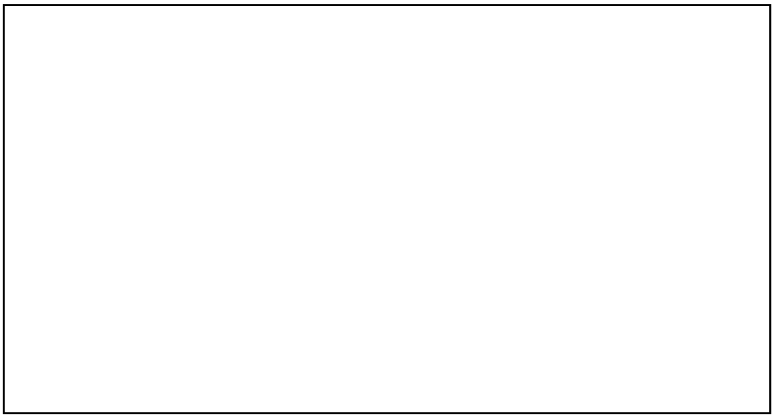

The diagram shows a rectangle.

Not drawn accurately

The rectangle is cut in half with one half thrown away.

This is repeated a number of times.

10 (a) Which size of rectangle is **not** possible after **three** cuts?

Circle your answer.

[1 mark]

4 cm by 24 cm 32 cm by 3 cm

16 cm by 12 cm 8 cm by 12 cm

10 (b) What fraction of the original rectangle is left after 3 cuts?

[2 marks]

Answer _____

8

Do not write outside the box

11

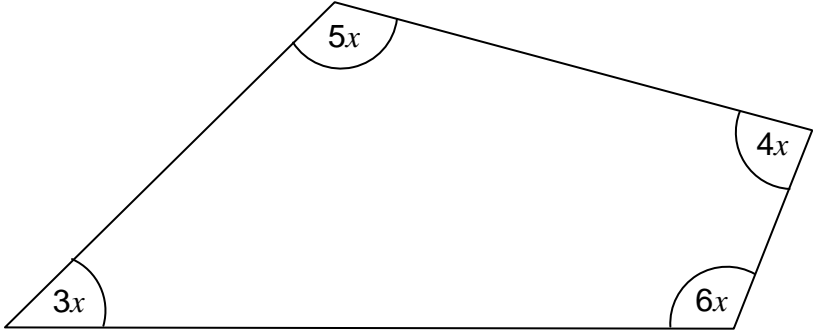

Work out the value of x.

Not drawn accurately

[3 marks]

Answer _____ degrees

Do not write outside the box

12 Last season a football club sold 8000 season tickets at £250 each.

This season the season ticket price is reduced by 20% to £200

If the club sell 20% **more** tickets will the amount of money they receive increase, decrease or stay the same?

You **must** show your working

[5 marks]

Answer _____

Turn over for the next question

8

Do not write outside the box

13 Solve $8x - 3 = 6x - 9$

[3 marks]

$x =$ _____

14 How many sixths are in 1.5 ?

Circle your answer.

[1 mark]

4 6 9 15

15 What is 150% of 36 ?

Circle your answer.

[1 mark]

18 24 54 186

Do not write outside the box

16

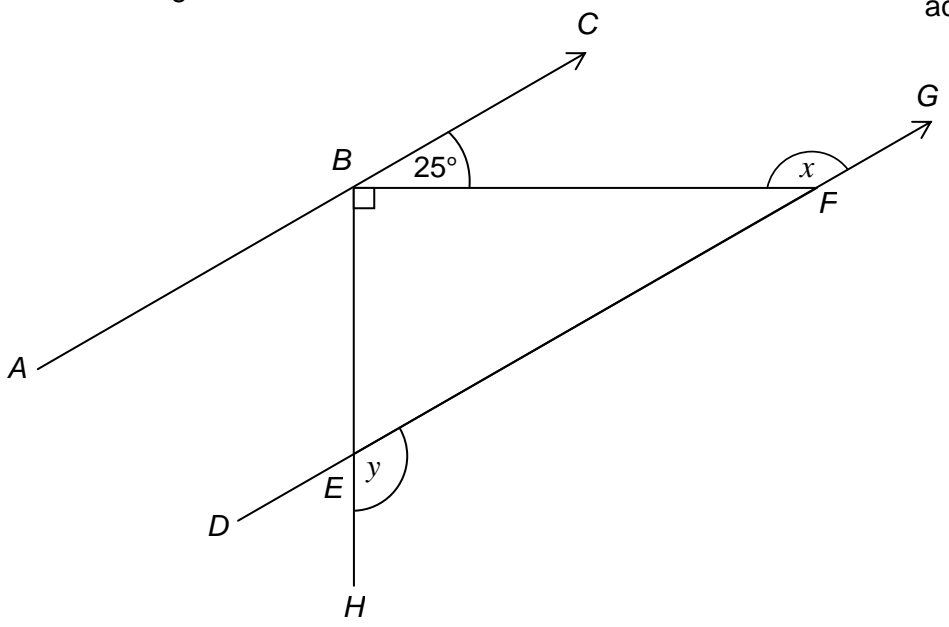

ABC and *DEFG* are parallel lines.

BEH is a straight line.

Not drawn accurately

16 (a) Work out the size of angle x.

[1 mark]

Answer _____ degrees

16 (b) Work out the size of angle y.

You **must** show your working, which may be on the diagram.

[2 marks]

Answer _____ degrees

8

Do not write outside the box

17 Harry is tiling a wall of area 25 m^2

A tub contains 15 kg of tile cement.

The instructions say 2 kg of tile cement will tile 1 m^2 of wall.

17 (a) How many tubs does Harry need to buy?

[3 marks]

Answer _____

17 (b) In fact, Harry uses more than 2 kg of tile cement per m^2

Without needing to buy more tubs,
what is the maximum amount he could use per m^2?

[2 marks]

Answer _____ kg

Do not write outside the box

18 Work out $\frac{3.6}{0.4}$

Circle your answer.

[1 mark]

90 9 0.9 0.09

19 Expand and simplify $3(2x - 5) + 4(2x + 1)$

[2 marks]

Answer _____

Turn over for the next question

8

Do not write outside the box

20

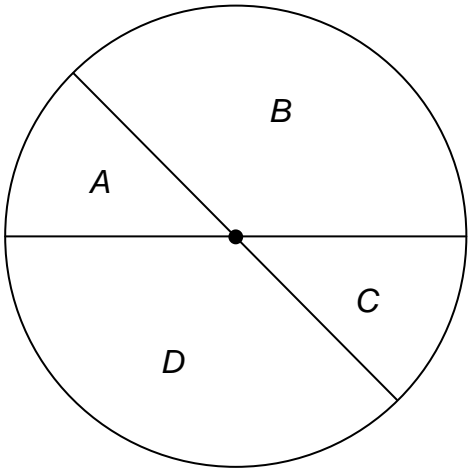

A circle has radius 6 cm

Two diameters split the circle into four sectors, as shown.

Not drawn accurately

Area of sector A : Area of sector B = 1 : 3

Work out the area of sector A.

Give your answer in terms of π.

[3 marks]

Answer _____ cm^2

Do not write outside the box

21 The table shows information about the times for 100 people to complete a task.

Time, t, (minutes)	**Frequency**
$0 < t \leqslant 5$	17
$5 < t \leqslant 10$	28
$10 < t \leqslant 15$	33
$15 < t \leqslant 20$	22

The shortest time was 3 minutes 40 seconds.

21 (a) Work out the **greatest** possible range of times.

[2 marks]

Answer _____ minutes _____ seconds

21 (b) Jack says,

"The median time is exactly 10 minutes."

Give a reason why he **must** be incorrect.

[1 mark]

Turn over for the next question

6

Do not write outside the box

22 Work out the value of $\left(\sqrt{5}\right)^2 + \left(\sqrt{6}\right)^2 - \left(\sqrt{7}\right)^2$

You **must** show your working.

[1 mark]

Answer _____

Do not write outside the box

23

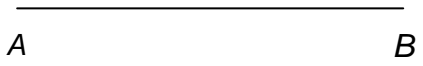

Using ruler and compasses,

construct a triangle ABC so that

BC is perpendicular to AB

$AC = 9$ cm

AB has been drawn for you.

[3 marks]

4

Do not write outside the box

24 A bag contains 20 counters.

10 of the counters are red, 8 are blue and 2 are yellow.

Three counters are taken out at random.

24 (a) If all three of these counters are the **same** colour, what is the probability that the next counter taken out at random is yellow?

[1 mark]

Answer _____

24 (b) If all three of these counters are **different** colours, what is the probability that the next counter taken out at random is yellow?

[1 mark]

Answer _____

Do not write outside the box

25 List the integers that satisfy both these inequalities.

$2x + 7 < 0$

and $x > -10$

[2 marks]

Answer _____

26 y is directly proportional to x.

Complete the table.

[2 marks]

x	-8	0	7
y			63

Turn over for the next question

6

Do not write outside the box

27 (a) Complete the table of values for $y = x^2 - 2x$

[2 marks]

x	–1	0	1	2	3
y		0	–1		

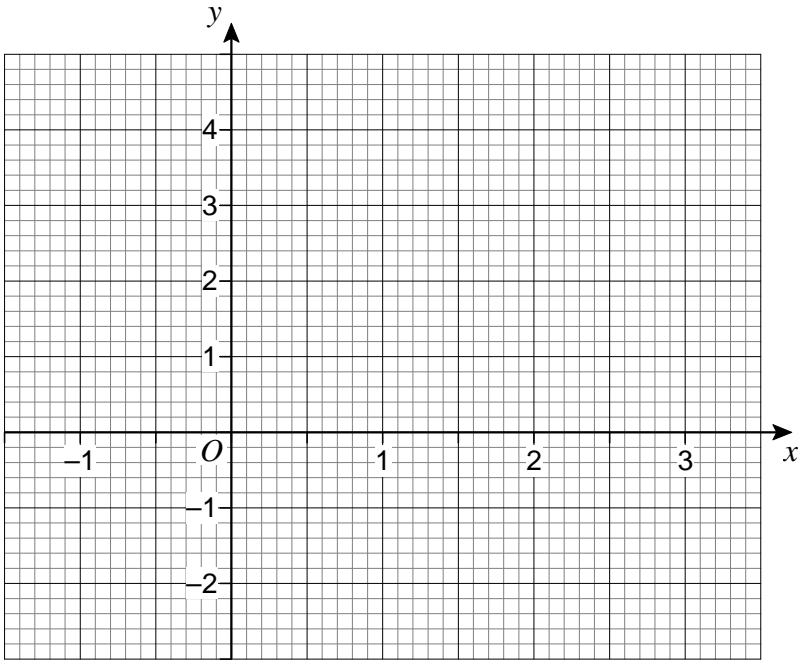

27 (b) Draw the graph of $y = x^2 - 2x$ for values of x from –1 to 3

[2 marks]

27 (c) Write down the coordinates of the turning point of the graph.

[1 mark]

Answer (_____ , _____)

Do not write outside the box

28 Jon is drawing a quadrilateral.

The length of each side is 5.2 cm to 1 decimal place.

28 (a) Complete the error interval for the length of one side.

[2 marks]

Answer _____ cm $\leqslant$ length $<$ _____ cm

28 (b) Complete the error interval for the perimeter.

[2 marks]

Answer _____ cm $\leqslant$ perimeter $<$ _____ cm

END OF QUESTIONS

9

There are no questions printed on this page

DO NOT WRITE ON THIS PAGE
ANSWER IN THE SPACES PROVIDED

Copyright Information

For confidentiality purposes, from the November 2015 examination series, acknowledgements of third party copyright material will be published in a separate booklet rather than including them on the examination paper or support materials. This booklet is published after each examination series and is available for free download from www.aqa.org.uk after the live examination series.

Permission to reproduce all copyright material has been applied for. In some cases, efforts to contact copyright-holders may have been unsuccessful and AQA will be happy to rectify any omissions of acknowledgements. If you have any queries please contact the Copyright Team, AQA, Stag Hill House, Guildford, GU2 7XJ.

Copyright © 2015 AQA and its licensors. All rights reserved.